CMTA Achievement Day **Sample Theory Exam** **Level D**

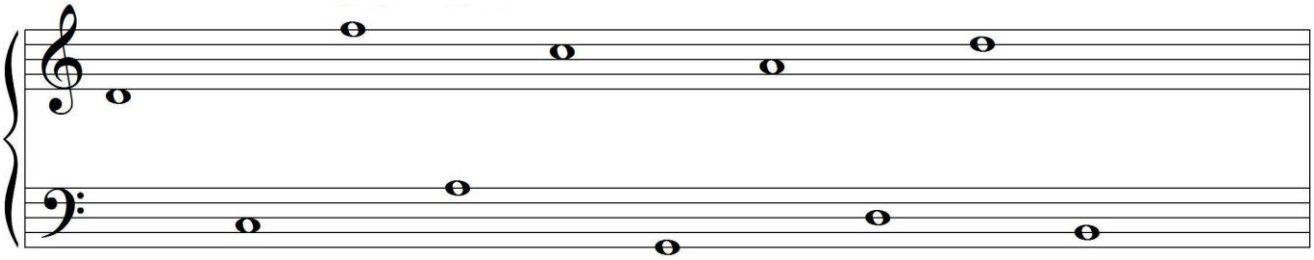

Write the letter name of each note.

____ ____ ____ ____ ____ ____ ____ ____ ____ ____

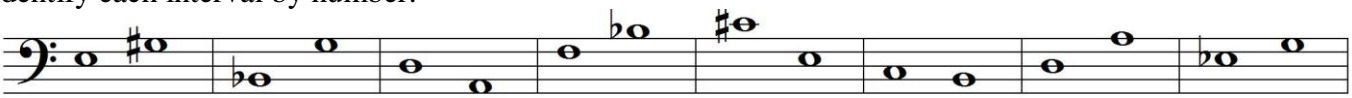

Identify each interval by number.

_____ _____ _____ _____ _____ _____ _____ _____

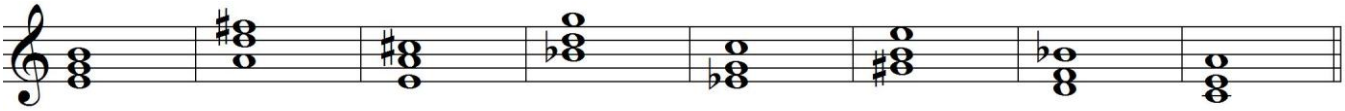

Identify each triad by letter name and chord quality (Major or minor). (Ex: C Major)

_____ _____ _____ _____ _____ _____ _____ _____

Draw <u>one</u> note that equals each group of notes.

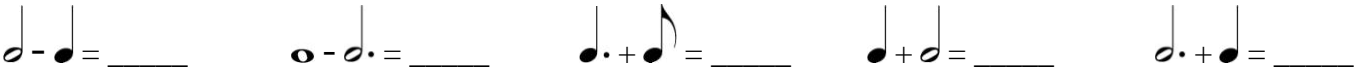

Identify each key signature in major and also in minor where indicated.

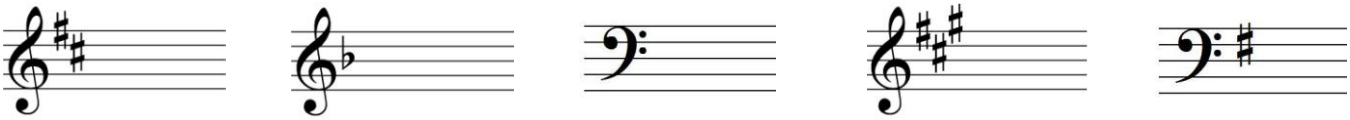

_____M _____m _____M _____m _____M ____m _____M _____M _____m

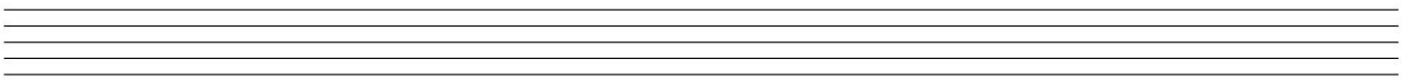

Write the E Major scale with proper sharps or flats.

Write the order of sharps as they appear in a key signature from left to right.

_____ _____ _____ _____ _____ _____ _____

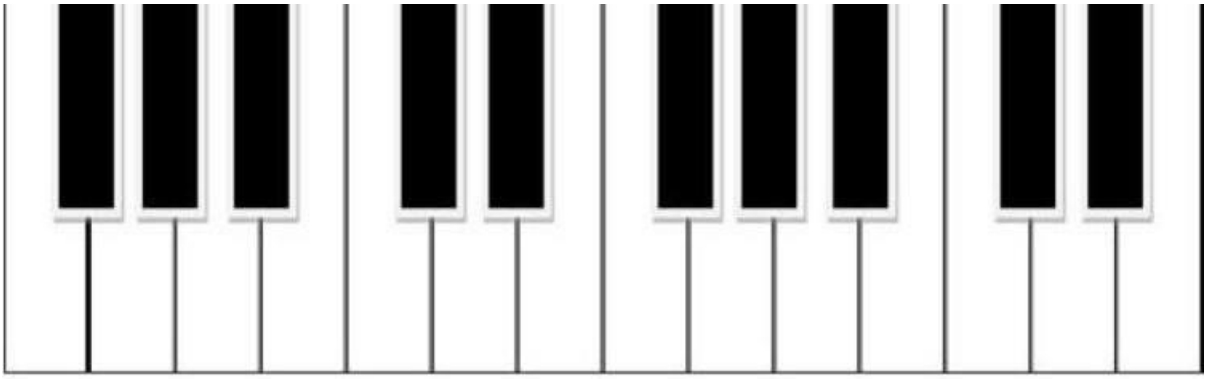

Write the letter of the correct answer in the blank.

_____	Diminuendo	A.	
_____	Crescendo	B.	
_____	End	C.	8va
_____	Fermata	D.	
_____	Go back to the beginning	E.	
_____	Go back to the sign	F.	***D. C.***
_____	Octave higher	G.	***D. S.***
_____	Eighth rest	H.	
_____	Accent	I.	***Fine***